Number Shape Addition to 10

Use the number shapes to work out the answer to each addition question. Write out the full number sentence below.

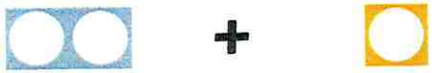

_____

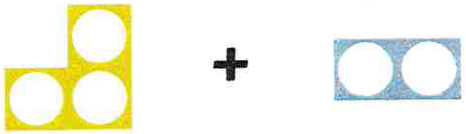

_____

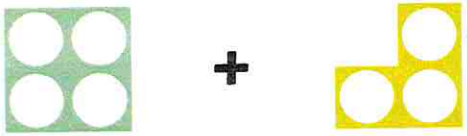

_____

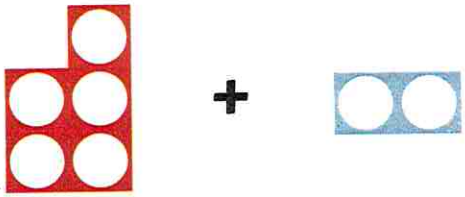

_____

visit twinkl.com

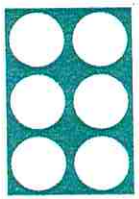

_____

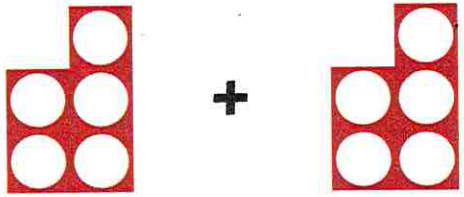

_____

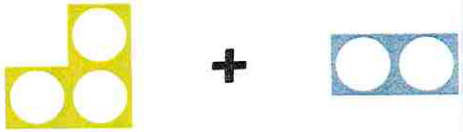

_____

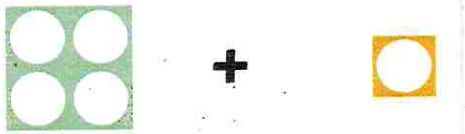

_____

visit twinkl.com

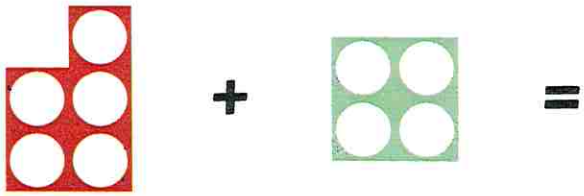

_____

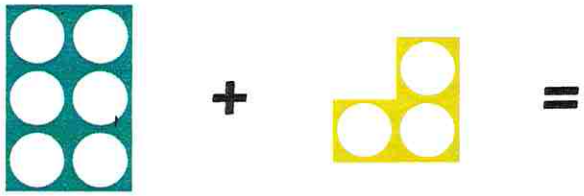

_____

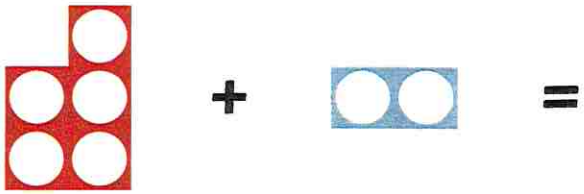

_____

Number Shape Addition to 10

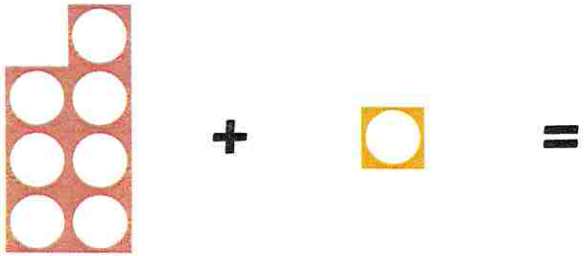

_____

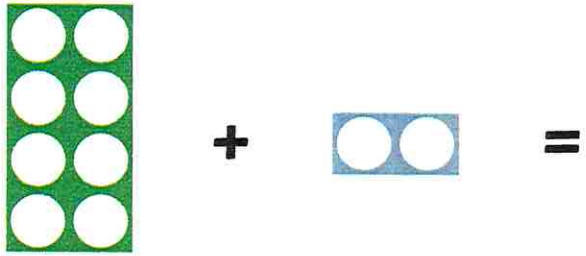

_____

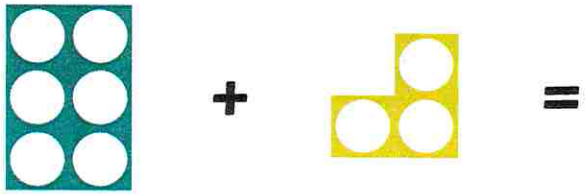

_____

Number Shape Subtraction to 10

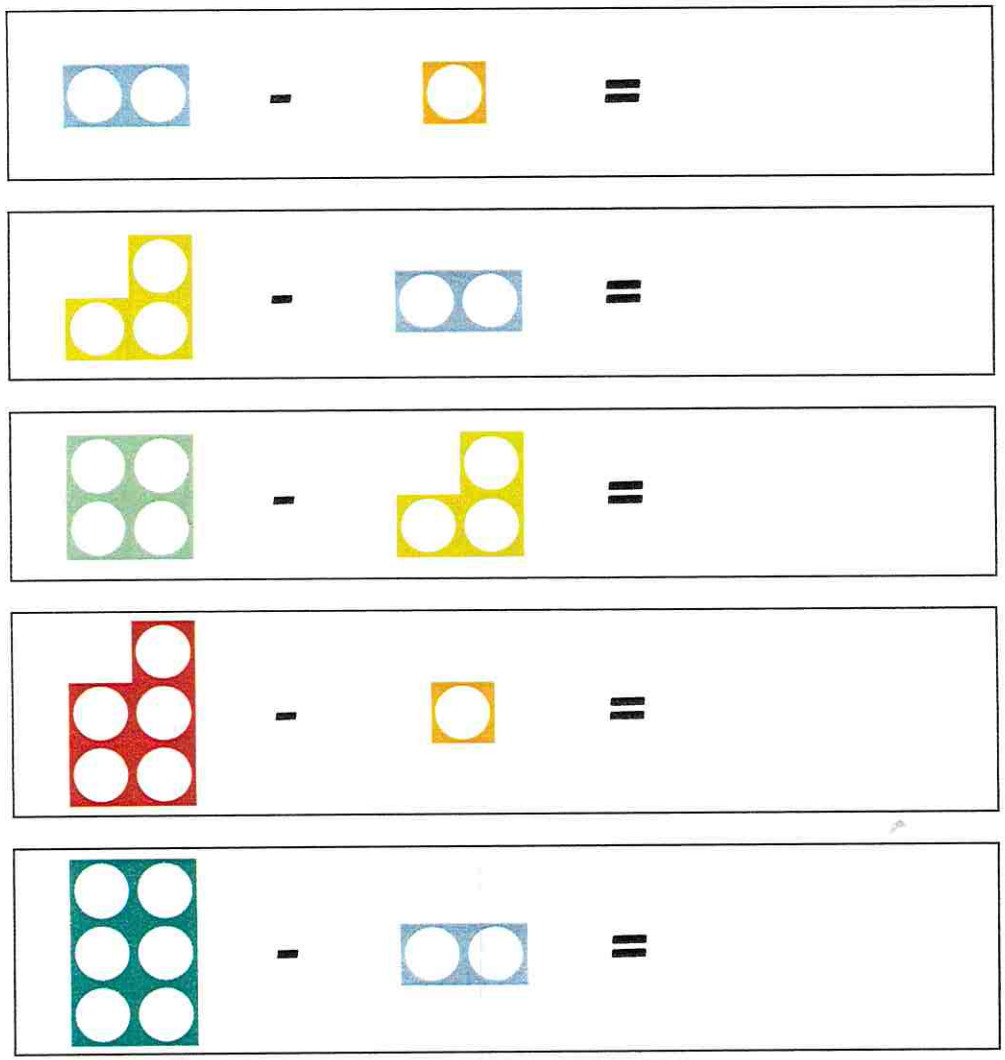

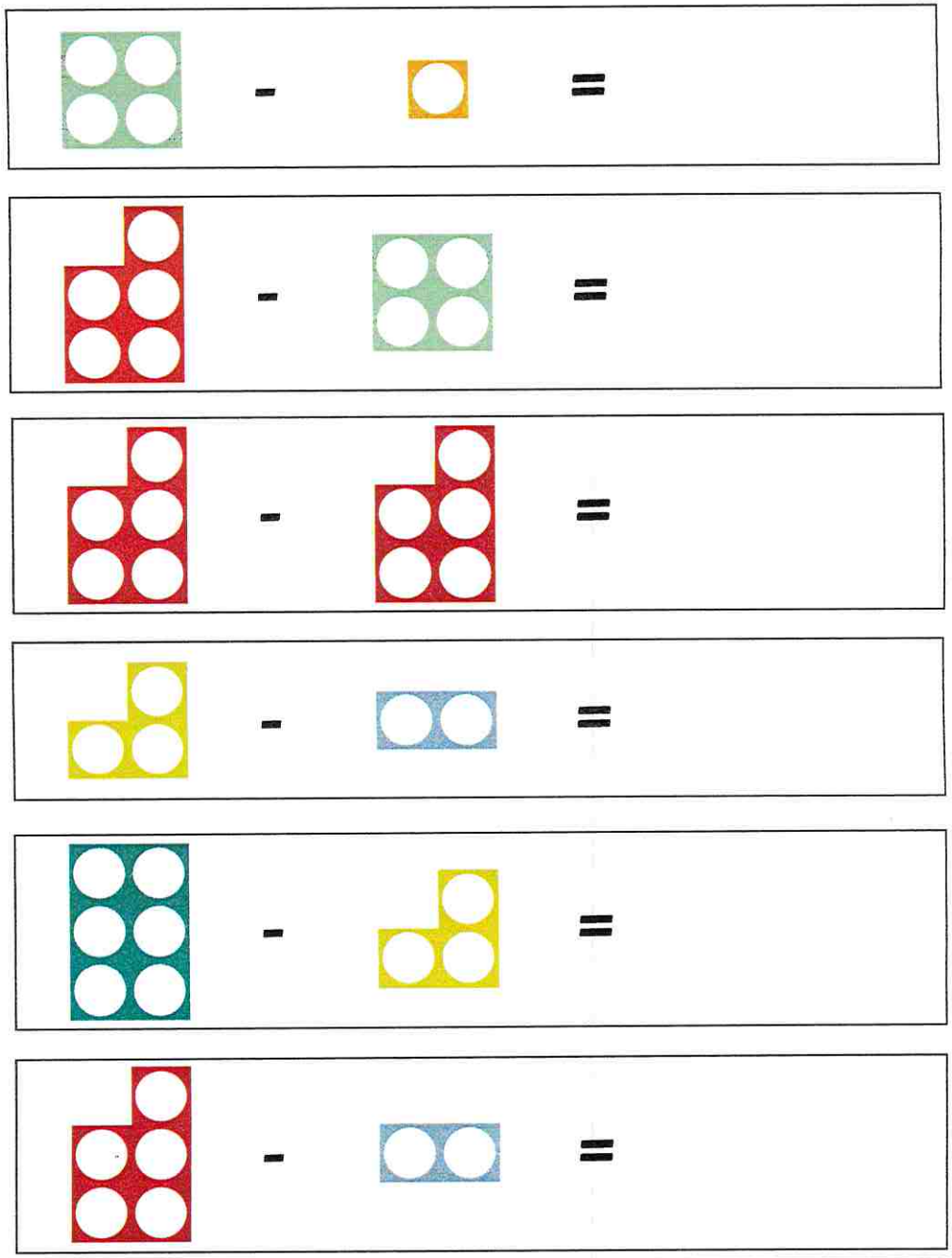

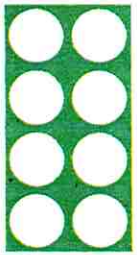

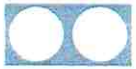

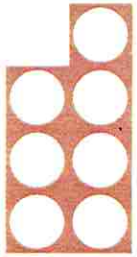

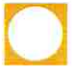

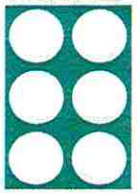

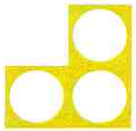

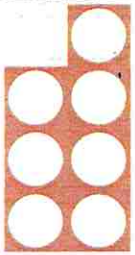

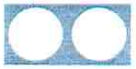

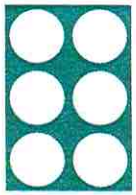

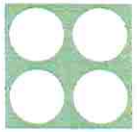

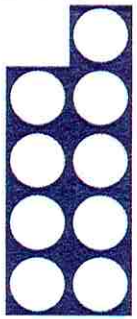

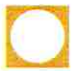

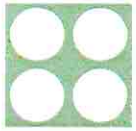

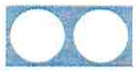

Use the number shapes to work out the answers to each subtraction question.

Shape Hunt

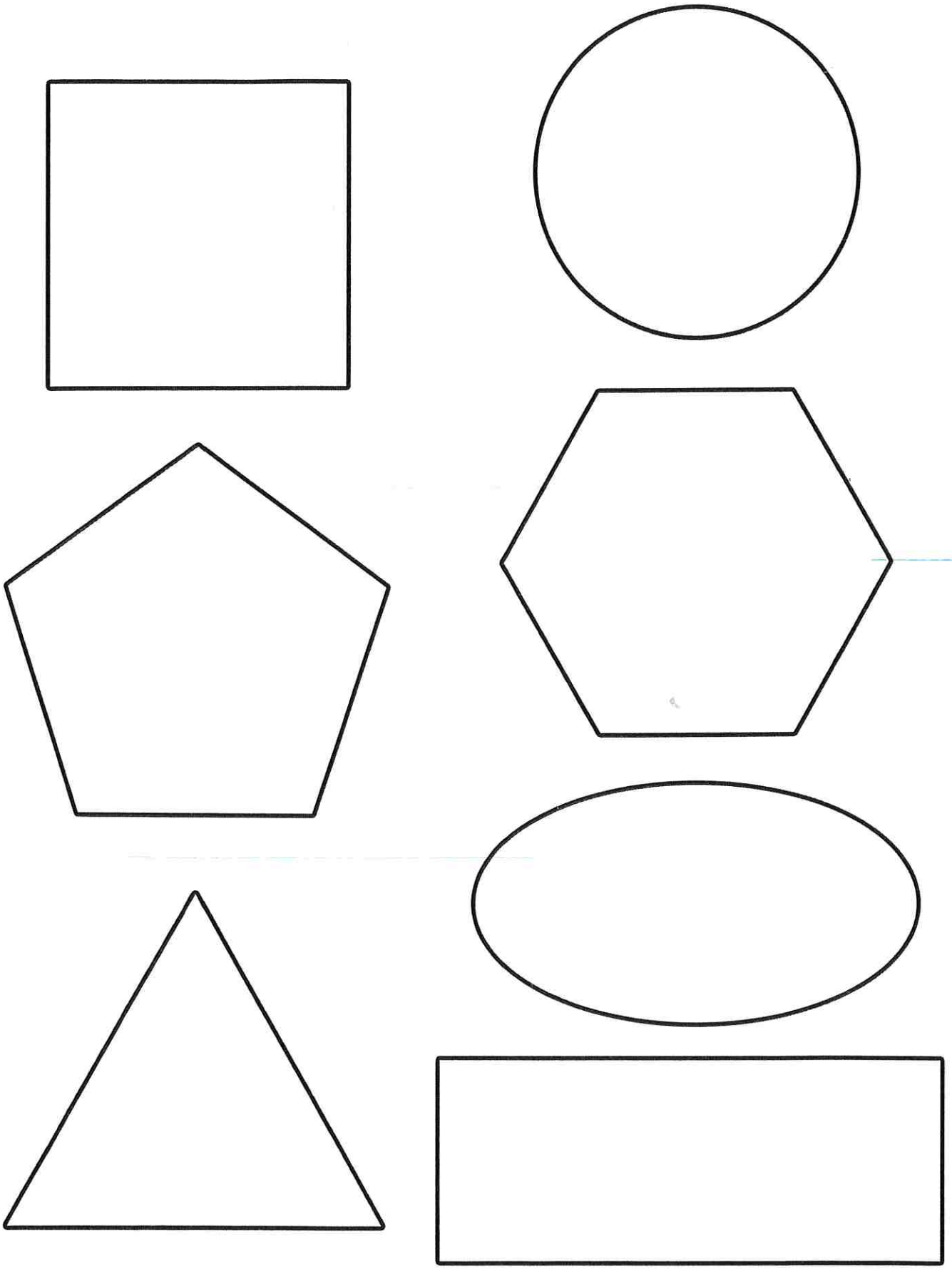

Colour the shapes as you see them. Which shape did you see the most?

twinkl

visit twinkl.com

twinkl Quality Standard Approved